Name: _____

provided by: TheTeachersCorner.net Time Worksheets

What Time Is It?

Write the time shown below each clock.

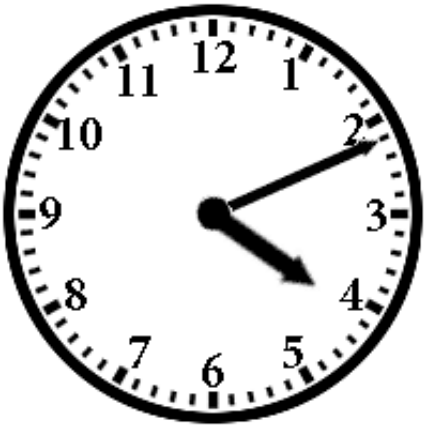

1. _____

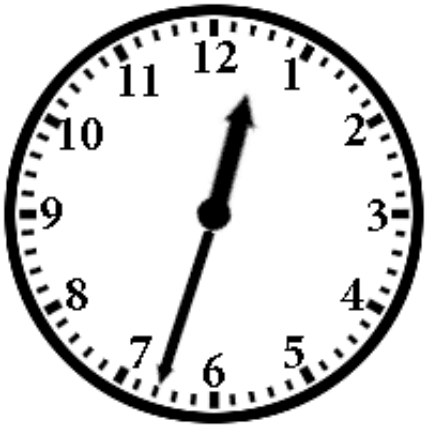

2. _____

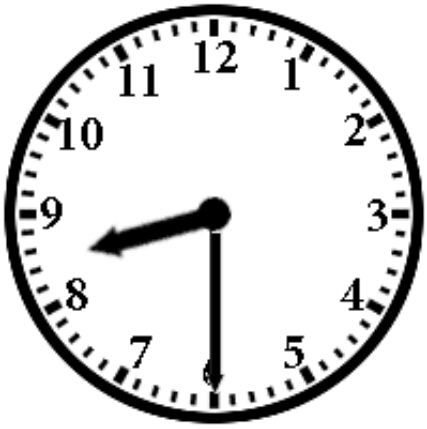

3. _____

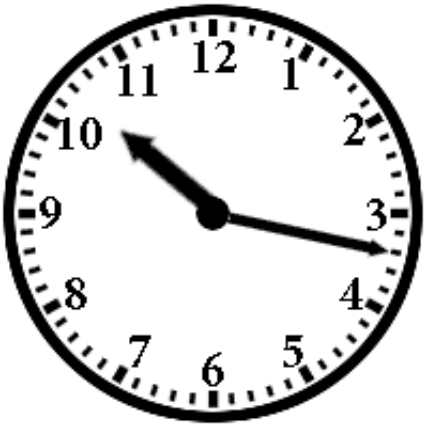

4. _____

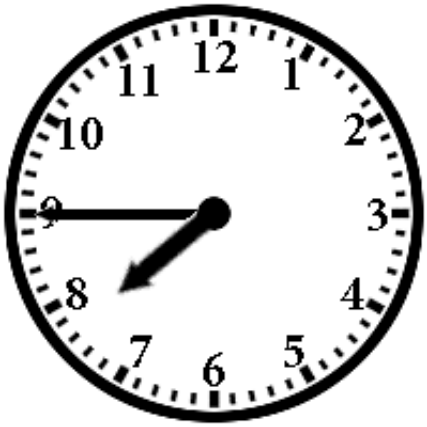

5. _____

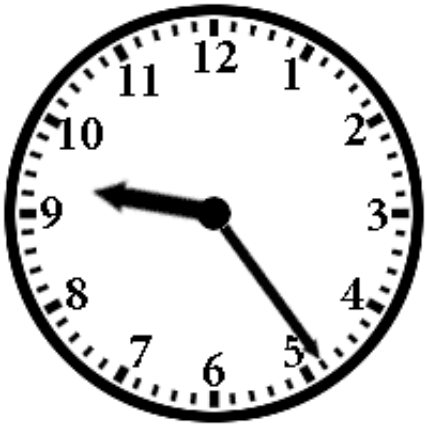

6. _____

Name: _____

provided by: www.TheTeachersCorner.net

What Time Is It? - KEY

Write the time shown below each clock.

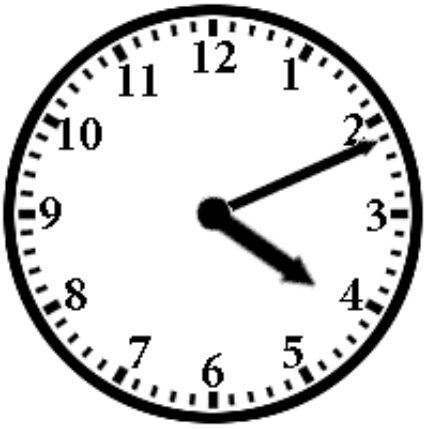

1. 04:11

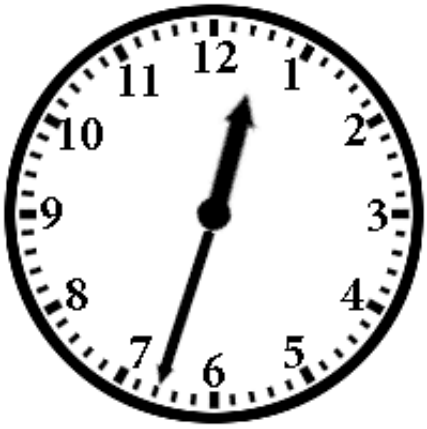

2. 12:33

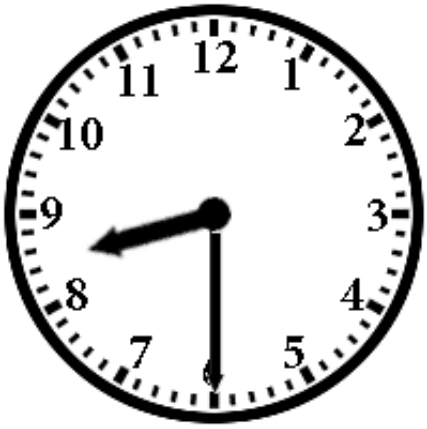

3. 08:30

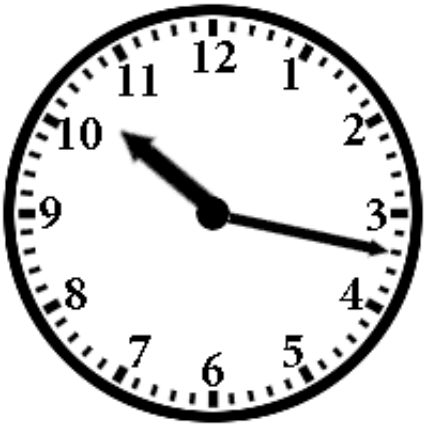

4. 10:17

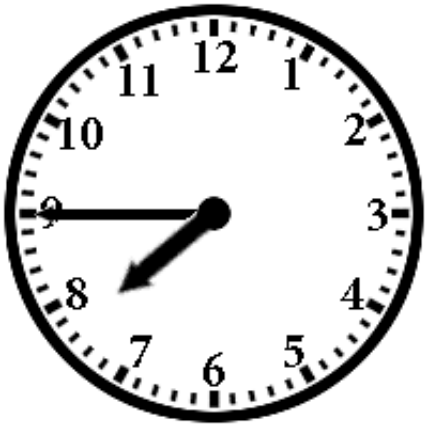

5. 07:45

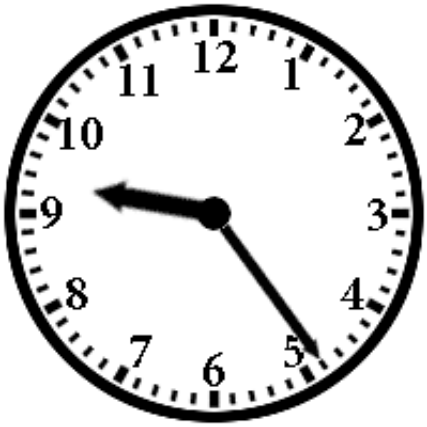

6. 09:24